Year 7F Homework – Half Term 3

Homework 1 – Due: _____

Make sure you log on to HegartyMaths for help if you need it.
The clip number is shown with the topic.

Equivalent Fractions (59/61)

Fill in the missing number in each of these equivalent fractions.

a) $\frac{2}{3} = \frac{\square}{9}$

b) $\frac{1}{5} = \frac{\square}{20}$

Pie Charts (427)

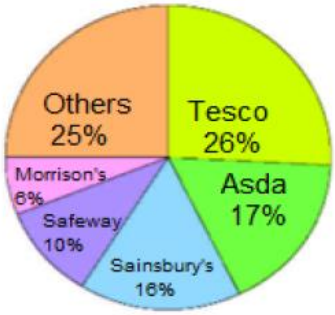

Which supermarket has the largest Market share?

Substitution (780)

$a = 4 \quad b = 3 \quad c = 6$

What is 5c?

Reflection (780)

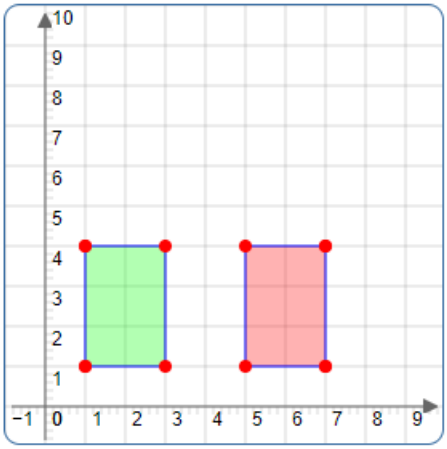

Draw the line of reflection

Homework 2 – Due: _____

Log onto HegartyMaths to watch the video and complete the quiz online. **Topic:** _____

My score was: _____

Homework 3 – Due: _____

Make sure you log on to HegartyMaths for help if you need it.
The clip number is shown with the topic.

Equivalent Fractions (59/61)

Find three equivalent fractions to each of the following:

a) $\frac{2}{5}$

b) $\frac{3}{4}$

Pie Charts (427)

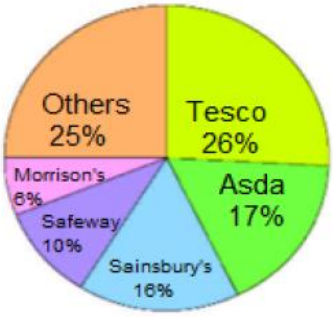

Which supermarket has the smallest market share?

Substitution (780)

$a = 4 \quad b = 3 \quad c = 6$

What is 5b + a ?

Reflection (780)

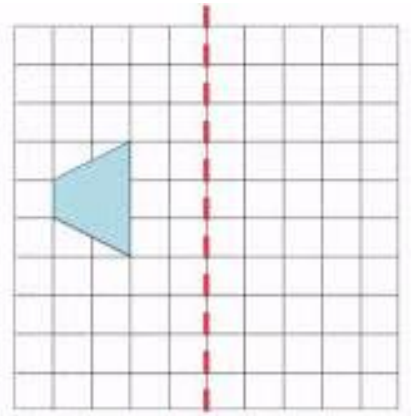

Reflect the shape using the line of reflection.

Homework 4 – Due: _____

Log onto HegartyMaths to watch the video and complete the quiz online. **Topic:** _____

My score was: _____

Homework 5 – Due: _____

Make sure you log on to HegartyMaths for help if you need it.
The clip number is shown with the topic.

Equivalent Fractions (59/61)

Here are six number cards.

2 4 6 8 10 12

Choose two of these six cards to make a fraction that is equivalent to $\frac{1}{6}$.

$\frac{\square}{\square}$

Pie Charts (427)

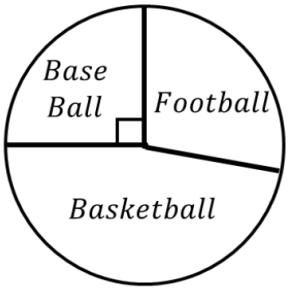

What fraction of people chose baseball?

Substitution (780)

$a = 4 \quad b = 3 \quad c = 6$

What is 2a + 3b - c ?

Reflection (780)

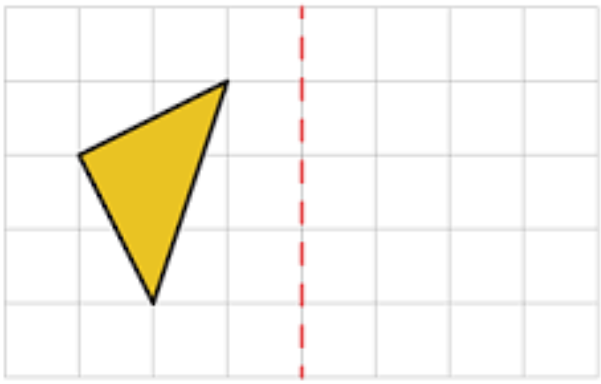

Reflect the shape using the line of reflection.

Homework 6 – Due: _____

Log onto HegartyMaths to watch the video and complete the quiz online. **Topic:** _____

My score was: _____